To know how to represent objects

1 Old McDonald has 5 cows.
Count out five counters to represent the cows and complete the table.

1	2			

2

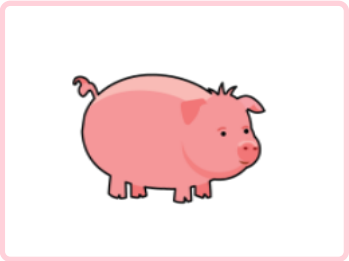

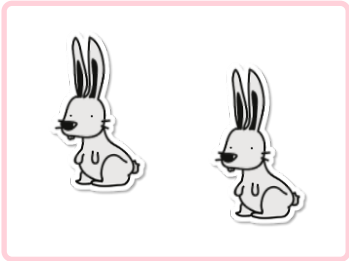

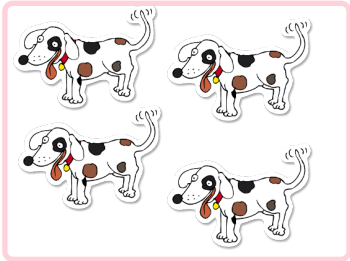

Use counters or cubes to represent the groups of animals.

3 Complete the missing parts.

Picture	Show it	Draw it	Number

Picture	Show it	Draw it	Number

Picture	Show it	Draw it	Number

© Third Space Learning 2022. You may photocopy this page.

To know how to represent objects

Question Number	Question	Answer
1	Old McDonald has 5 cows. Count out five counters to represent the cows and complete the table.	Pupils to use counters to show the number of cows and write the correct numeral underneath each one. 3, 4, 5
2	Use counters or cubes to represent the groups of animals.	1 counter/ cube, 2 counters/ cubes, 4 counters/ cubes
3	Complete the missing parts.	2 concrete resources, 2 in drawings, 2 3 concrete resources, 3 in drawings, 3 5 concrete resources, 5 in drawings, 5